8.1-8.2

REVIEW

Formulas

Circumference =

Area of a Rectangle =

Area of a Parallelogram =

Area of a Triangle =

Area of a Trapezoid =

Area of a Circle =

Formulas

Volume of a Prism =

Volume of a Cylinder =

Volume of a Cone=

Find the Area

1)

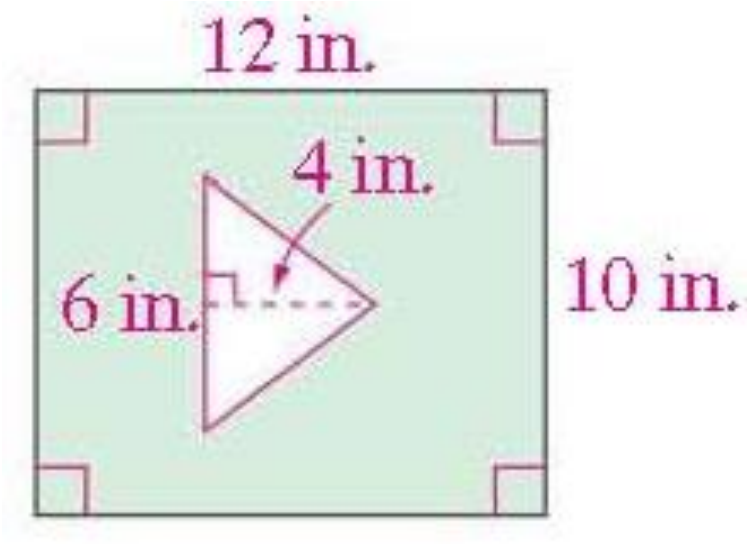

Find the Area

2)

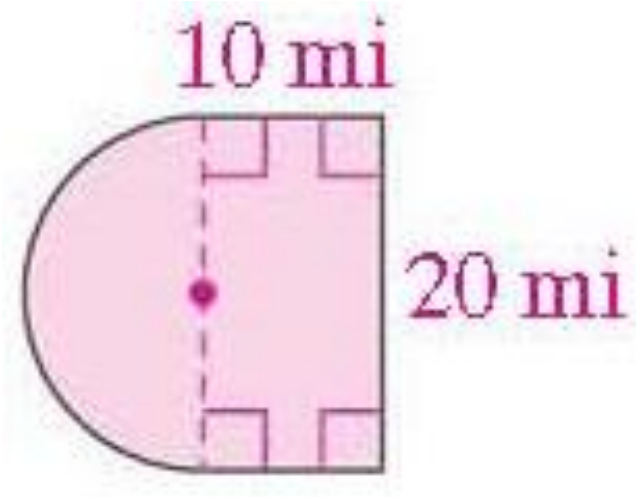

Review of Volume Formulas

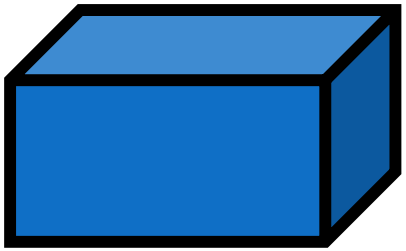

Rectangular Prism

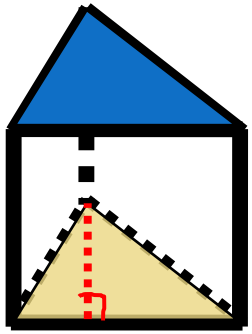

Triangular Prism

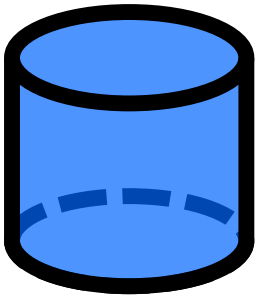

Cylinder

PRACTICE

3)

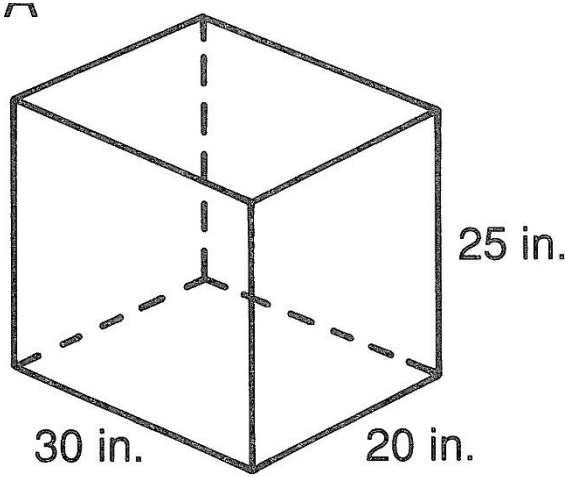

Find the volume

PRACTICE

4)

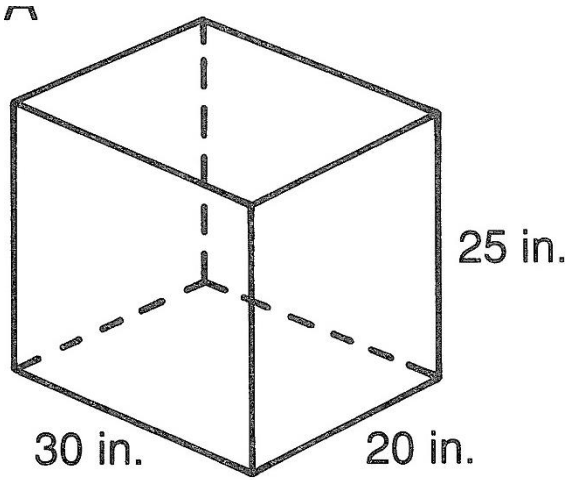

Find the surface area

PRACTICE

5)

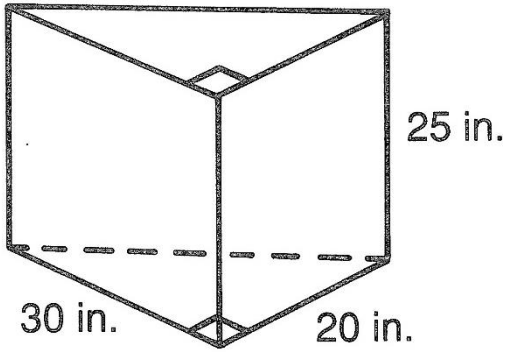

Find the volume

PRACTICE

6)

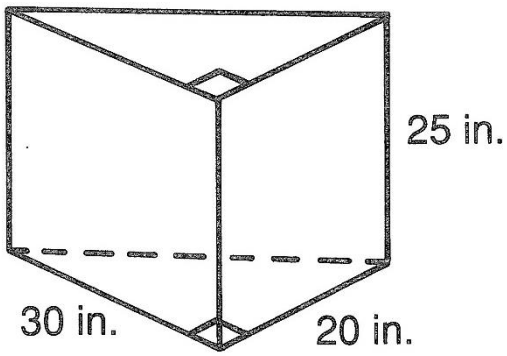

Find the surface area

PRACTICE

7)

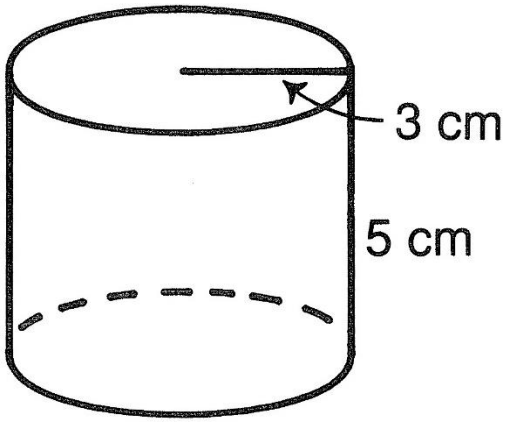

Find the volume

PRACTICE

8)

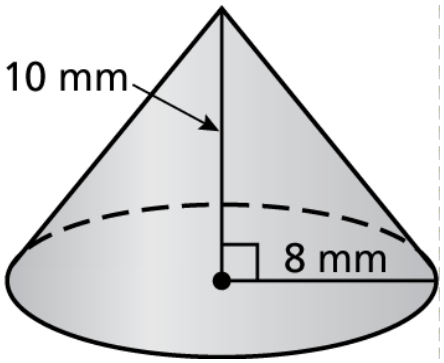

Find the volume