8.5

Special Right Triangles

45-45-90 Triangle

An Isosceles Right Triangle

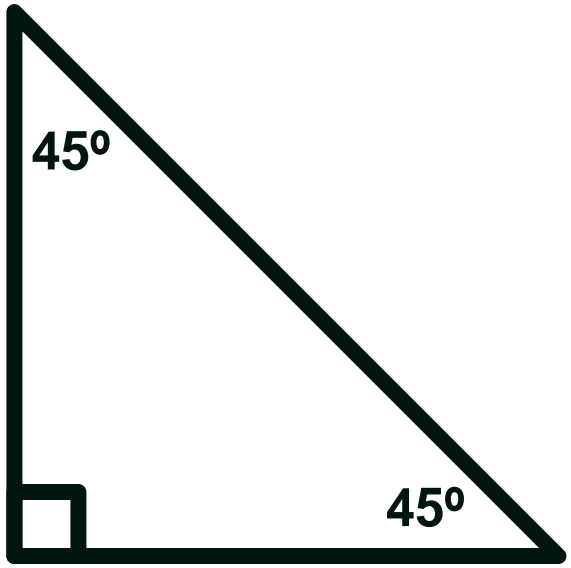

45-45-90 Triangle

An Isosceles Right Triangle

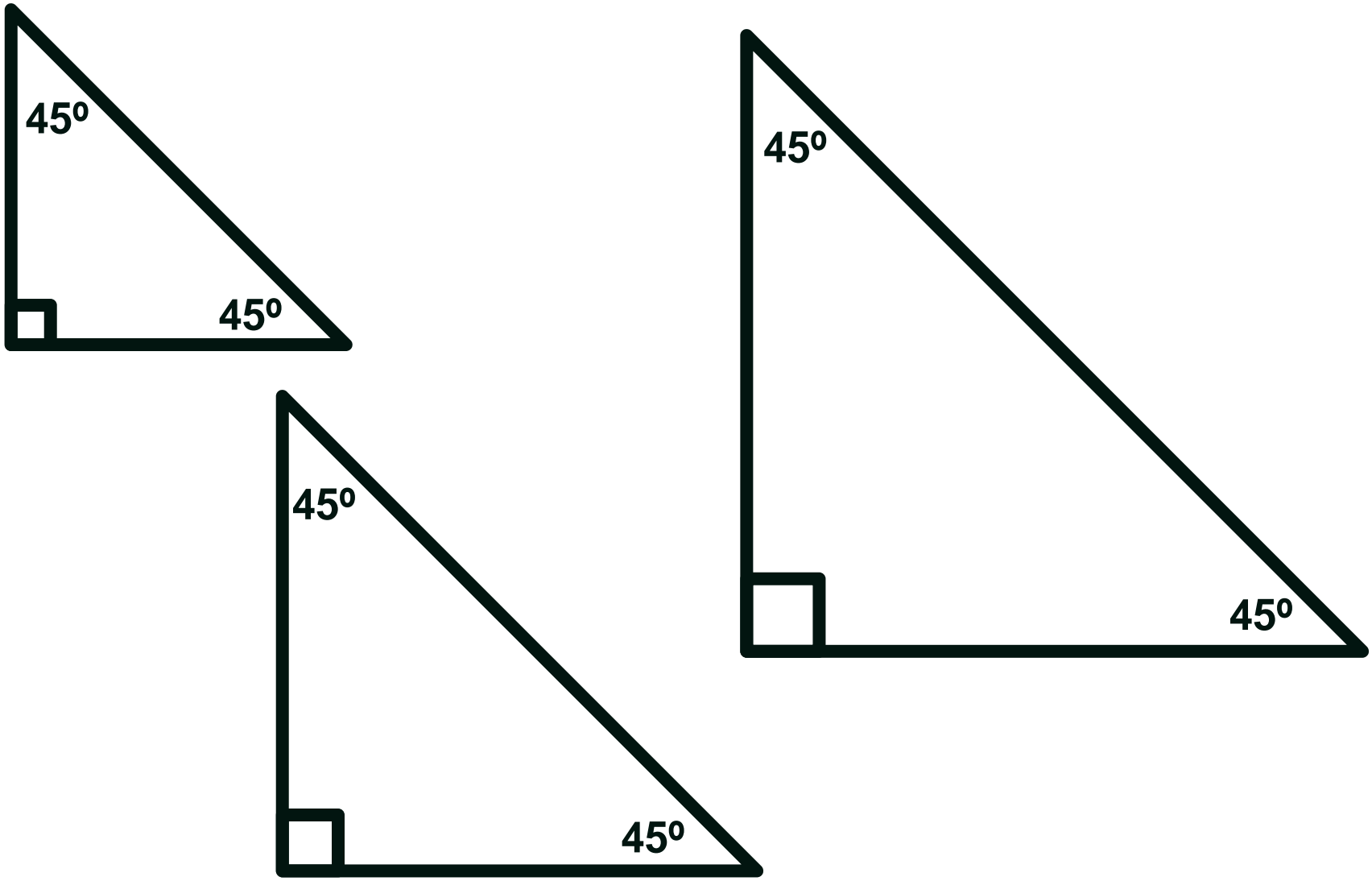

45-45-90 Triangle

An Isosceles Right Triangle

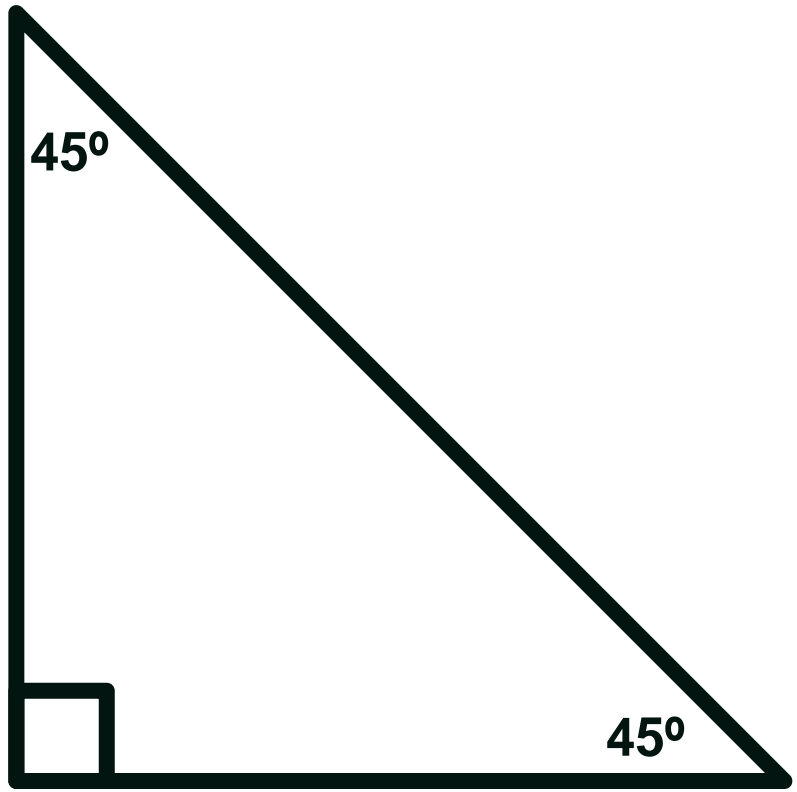

30-60-90 Triangle

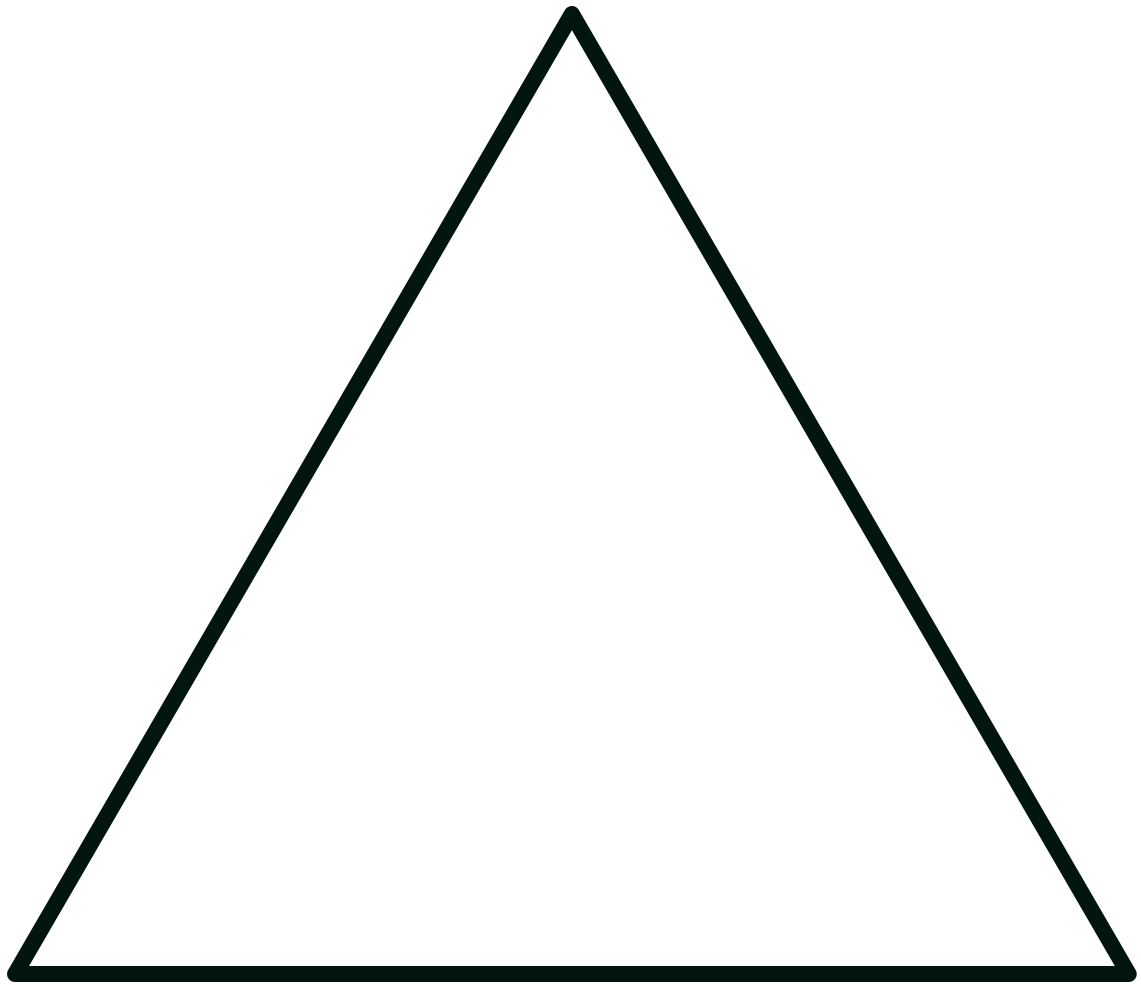

30-60-90 Triangle

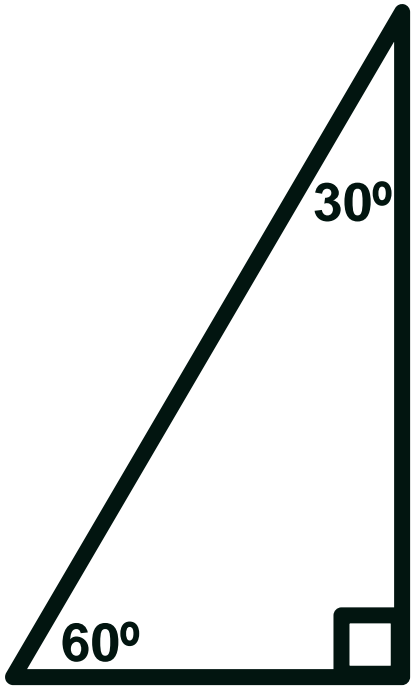

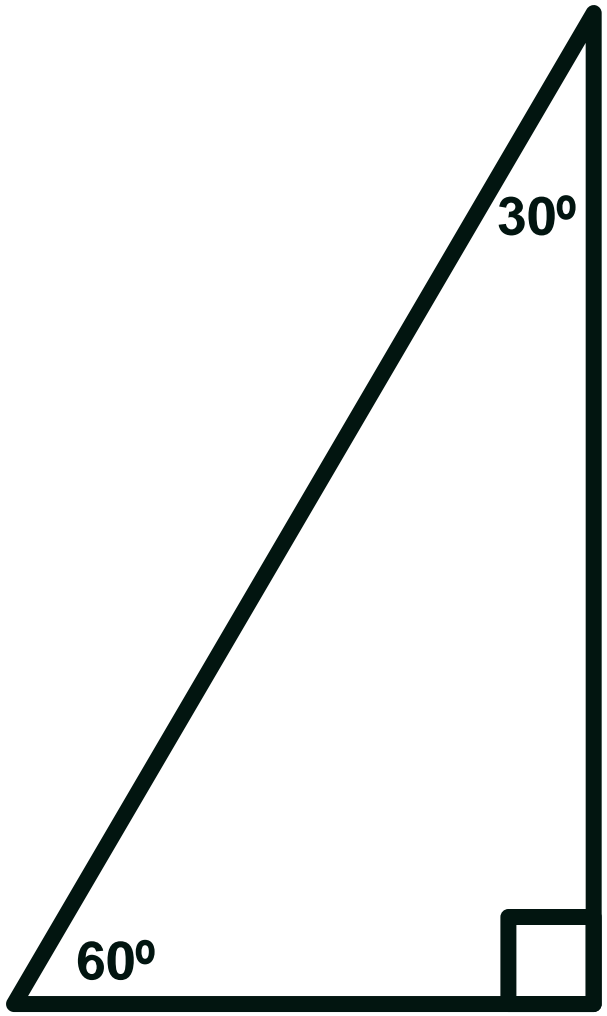

30-60-90 Triangle

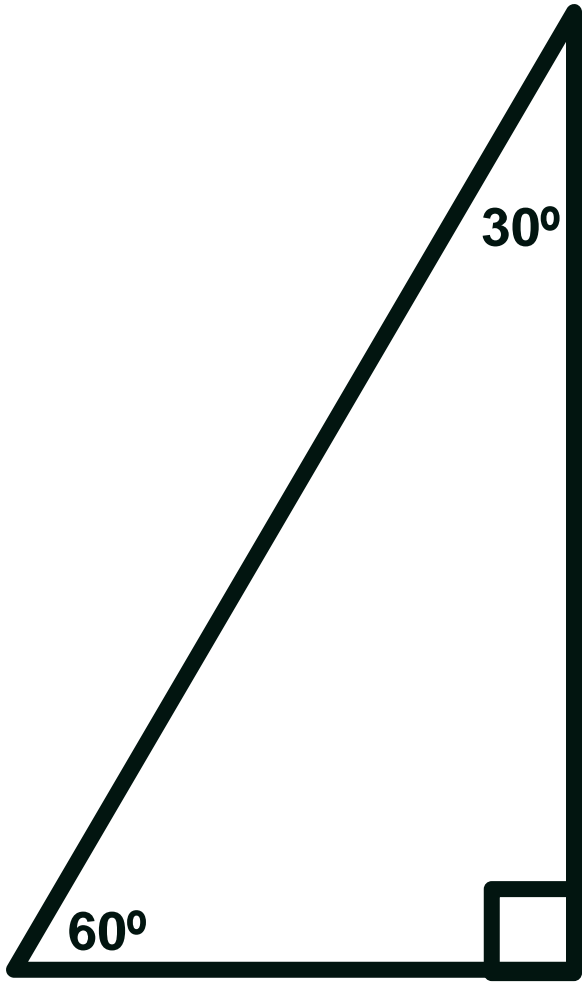

SPECIAL RIGHT TRIANGLES—45-45-90

Any right triangle contains a 90° angle. The remaining two angles must add up to 90°. When the two angles are each 45°, we have a special triangle called a 45-45-90 triangle.

The properties of a 45-45-90 triangle are as follows:

1) both legs are equal in length;

2) the hypotenuse is $\sqrt{2}$ times the length of a leg.

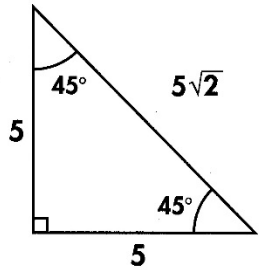

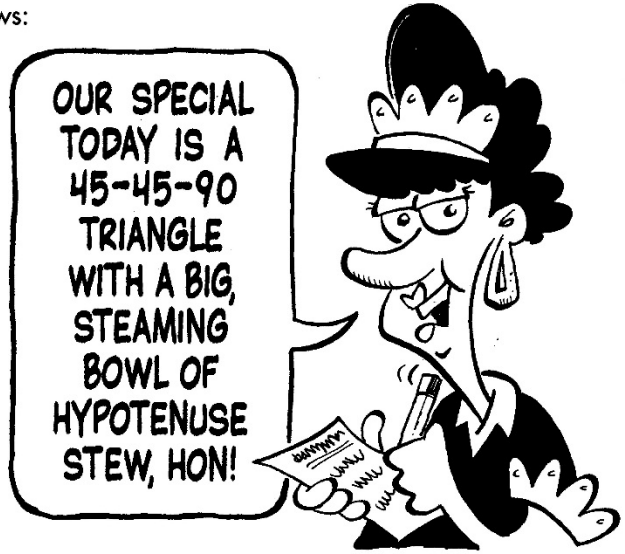

Look at the example below.

Find the missing lengths of the 45-45-90 triangles below.

1.

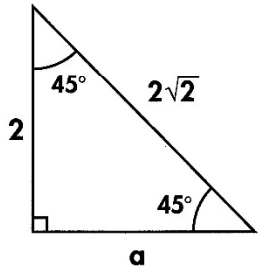

2.

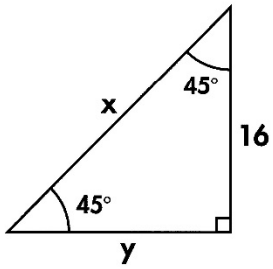

3.

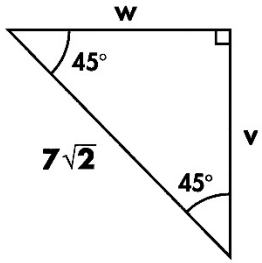

4.

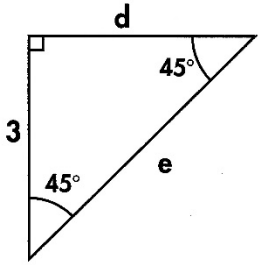

Special Right Triangles—30-60-90

Any right triangle contains a 90° angle. The remaining two angles must add up to 90°. When the other two angles are 30° and 60°, we have a special right triangle called a 30-60-90 triangle.

Here are the important properties of a 30-60-90 triangle:

1) the hypotenuse is twice as long as the leg opposite the 30° angle;

2) the side opposite the 30° angle is half the length of the hypotenuse;

3) the side opposite the 60° angle is $\sqrt{3}$ times the length of the shorter leg.

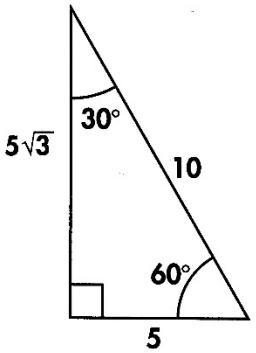

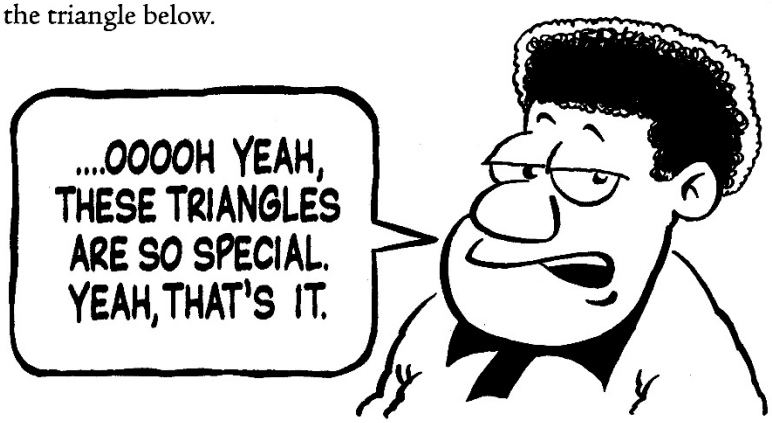

You can see these properties in the triangle below.

Find the missing sides in the 30-60-90 triangles below.

1.

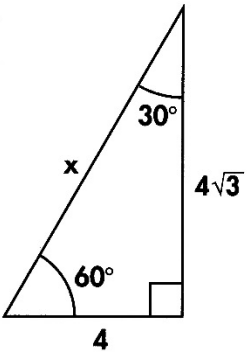

2.

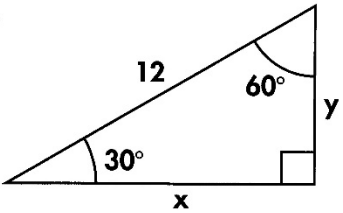

3.

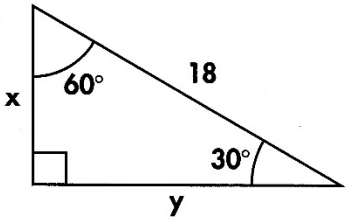

More Practice With 30-60-90 Triangles

Review the special properties of 30-60-90 triangles below.

1) The hypotenuse is twice as long as the leg opposite the 30° angle.

2) The side opposite the 30° angle is half the length of the hypotenuse.

3) The side opposite the 60° angle is $\sqrt{3}$ times the length of the shorter leg.

Find the missing lengths of the 30-60-90 triangles below.

1.

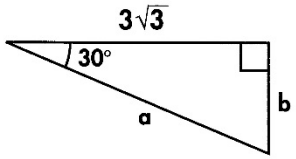

4.

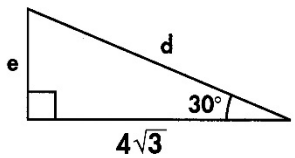

2.

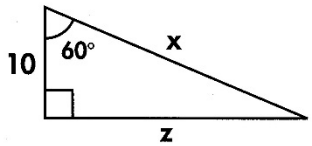

5.

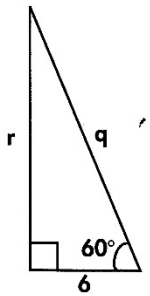

3.

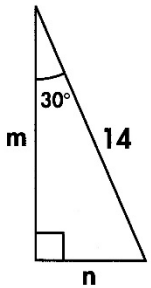

6.

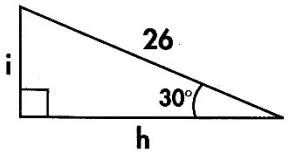

PRACTICE WITH 45-45-90 TRIANGLES

Use the special properties you have learned about 45-45-90 triangles to find the missing lengths of the triangles below. Here are the properties as a reminder:

1) both legs are equal in length;

2) the hypotenuse is $\sqrt{2}$ times the length of a leg.

1.

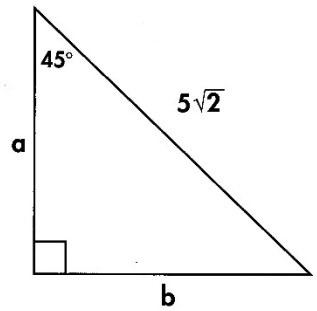

2.

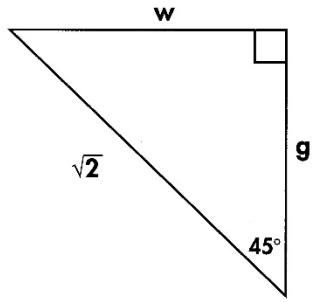

3.

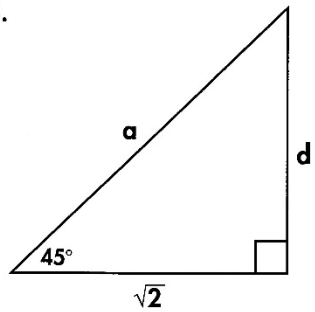

4.

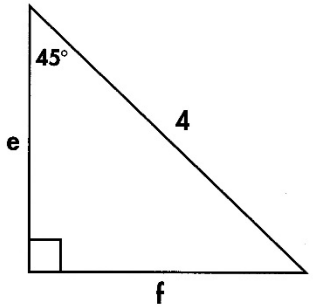

5.

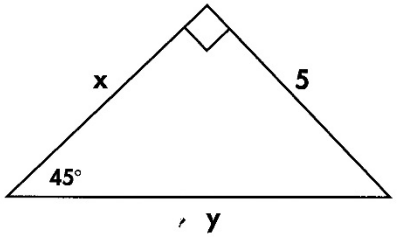

6.

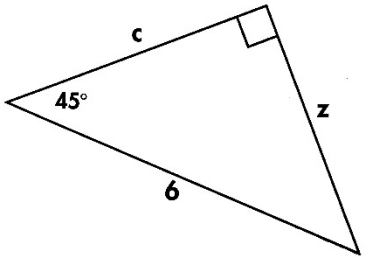